# Student Activity Construction 4

**Use in connection with the interactive file "construction 4" on the Student's CD.**

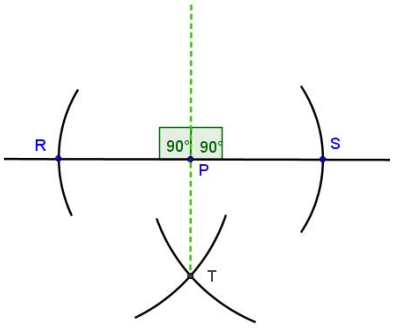

Construction 4: To construct a line perpendicular to a given line l, passing through a given point on l. (Compass)

1. Construct a line through P and a line through Q perpendicular to the lines segments given. Verify answers.

(i)

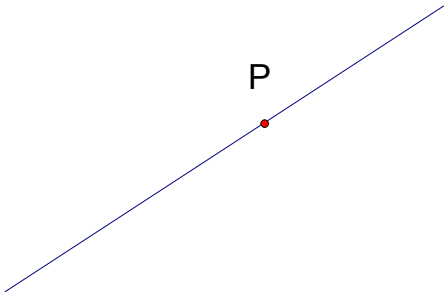


(ii)

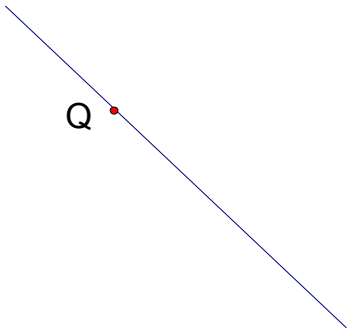

2.

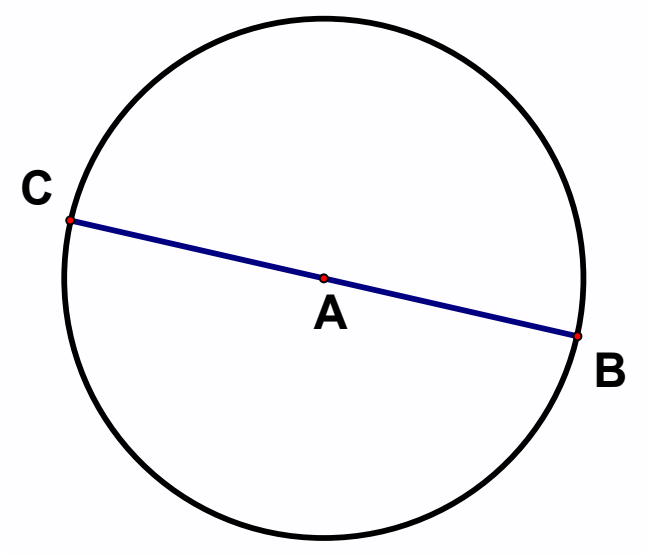

Construct a line through A perpendicular to [BC] and construct a line through B perpendicular to [CB]

Are these perpendicular lines passing through A and B parallel? _____

Give a reason for your answer. Reason _____