Student Activity Construction 8

Use in connection with the interactive file "construction 8" on the Student's CD.

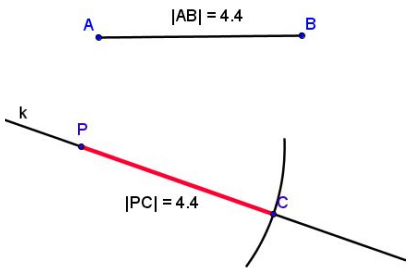

Construction 8: To construct a line segment of a given length on a given ray.

1.

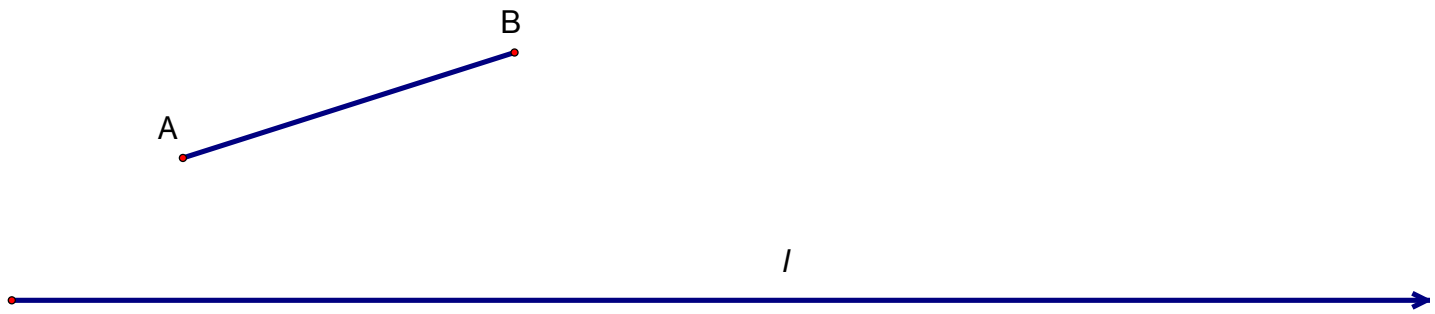

Mark of on the ray *l* a line segment equal in length to the line segment AB

2.

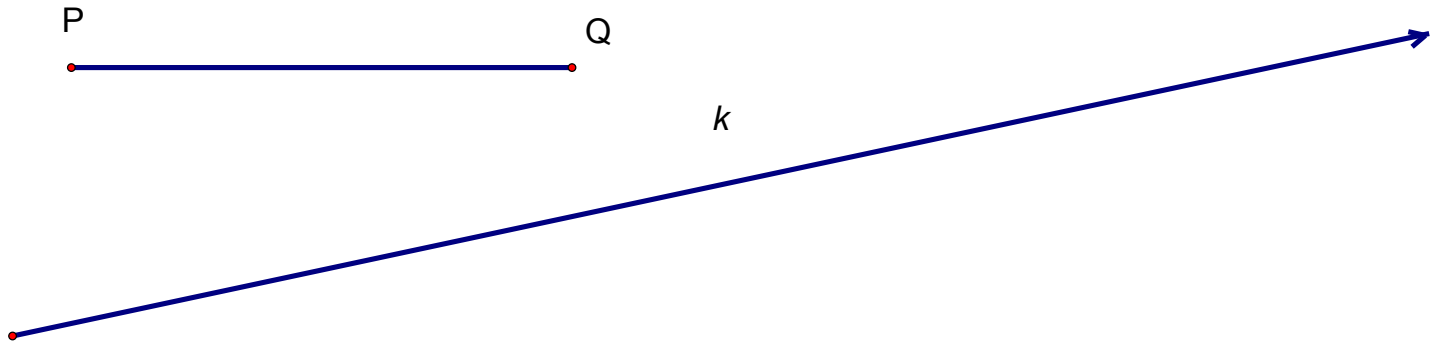

Mark ofF on the ray *k* a line segment equal in length to the line segment PQ

3.

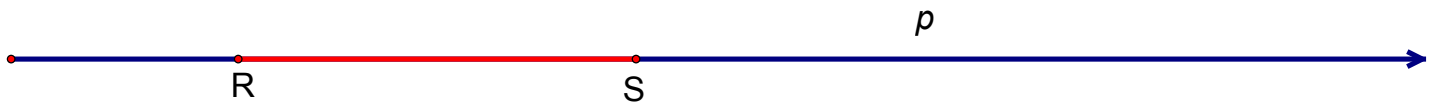

[RS] is a line segment on the ray *p*. Construct a copy of [RS] above and parallel to the ray *p*.