<u>Student Activity:</u> To investigate subtraction of Integers

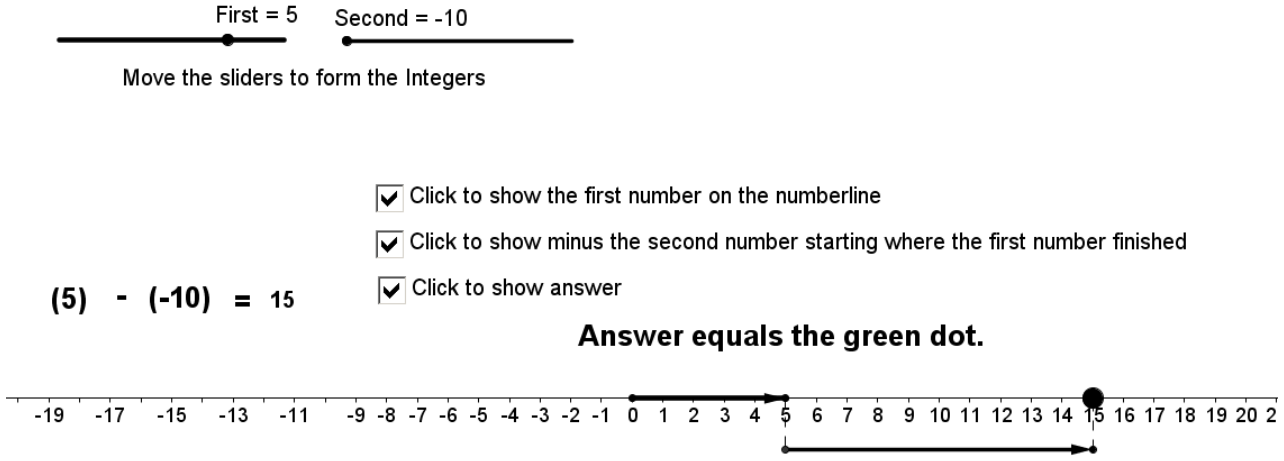

Use in connection with the interactive file, 'Subtracting Integers', on the Student's CD.

1.

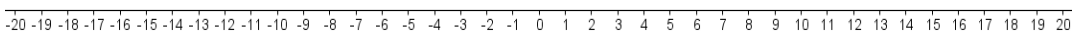

Show 4 + 2 on the number line.

2.

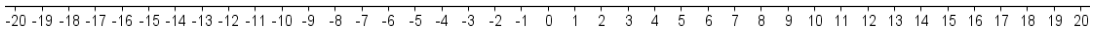

Show 4 – 2 on the number line.

3.

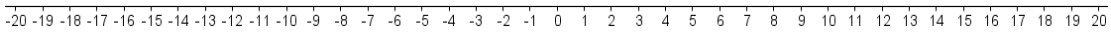

Show 4 – (– 2) on the number line.

4.

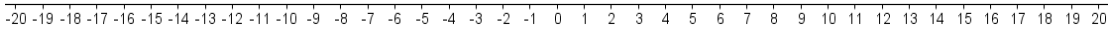

Show 5 – (– 3) on the number line.

5.

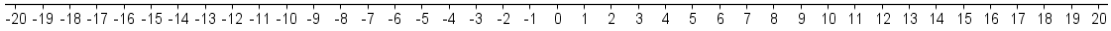

Show –5 – (– 3) on the number line.

6. If the temperature in a certain town is minus three degrees and you are told that it will be two degrees colder the next day, what temperature will it be the next day? Show your calculations.

_____

7. If the temperature in a certain town is minus three degrees and you are told that it will be two degrees warmer the next day, what temperature will it be the next day? Show your calculations.

_____

8. If the temperature in a certain town is three degrees and you are told that it will be five degrees colder the next day, what temperature will it be the next day? Show your calculations.

_____

9. If you were on the minus one floor in a lift and you went up four floors, what floor would you be on? Show your calculations.

_____

10. Fill in the following answers:

(a) $-4 + 1 =$

(b) $-4 + 0 =$

(c) $-4 - 1 =$

(d) $-4 - 5 =$

(a) $3 - 3 =$

(b) $3 - 2 =$

(c) $3 - 1 =$

(d) $3 - 0 =$

(e) $3 - (-1) =$

(f) $3 - (-2) =$

(g) $3 - (-3) =$

(h) $3 - (-4) =$

(i) $-5 - (-1) =$

(j) $-9 - (4 - (-3) =$